Area of a Trapezium

1)

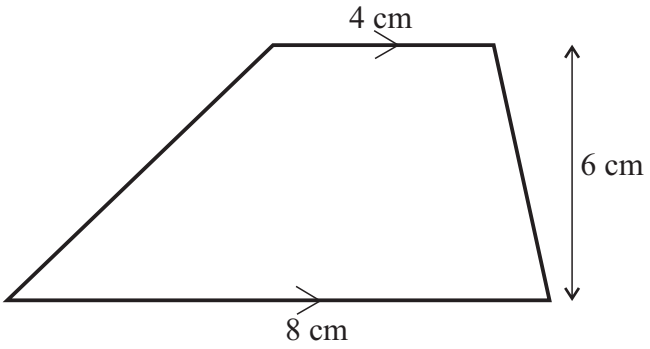

Find the area of this trapezium.

2)

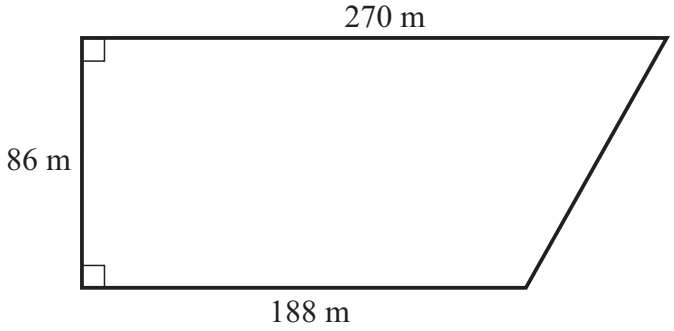

The diagram shows a field.

Work out the area of the field.

3)

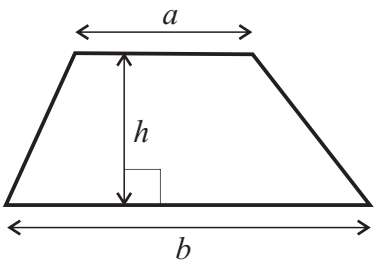

In the trapezium, $a = 6.6$ cm, $b = 8.4$ cm and $h = 3.6$ cm.

Work out the area of the trapezium.

4)

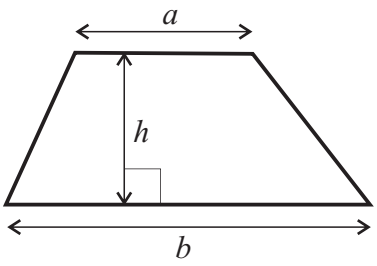

In the trapezium below, the area is 45 cm^2.
$a = 5$ cm and $b = 10$ cm.

Calculate the height, h, of the trapezium.